KTest

更に上のクオリティ　更に上のサービス

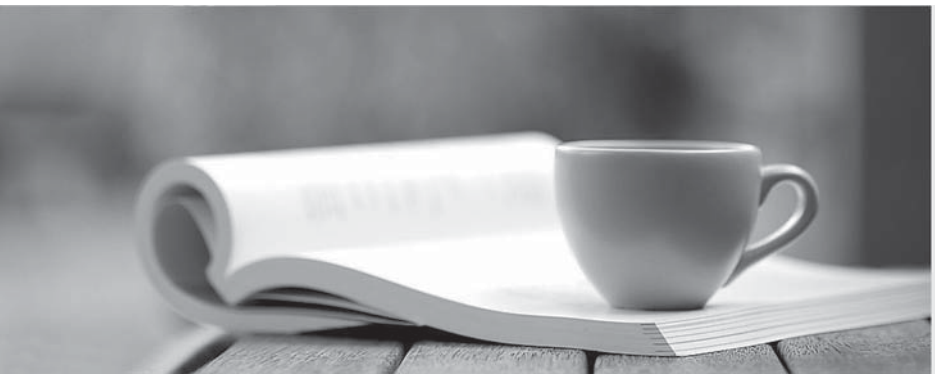

問題集

http://www.ktest.jp

1年で無料進級することに提供する

Exam : **9L0-964**

Title : Final Cut Pro 6 Level 1 Exam

Version : Demo

1.

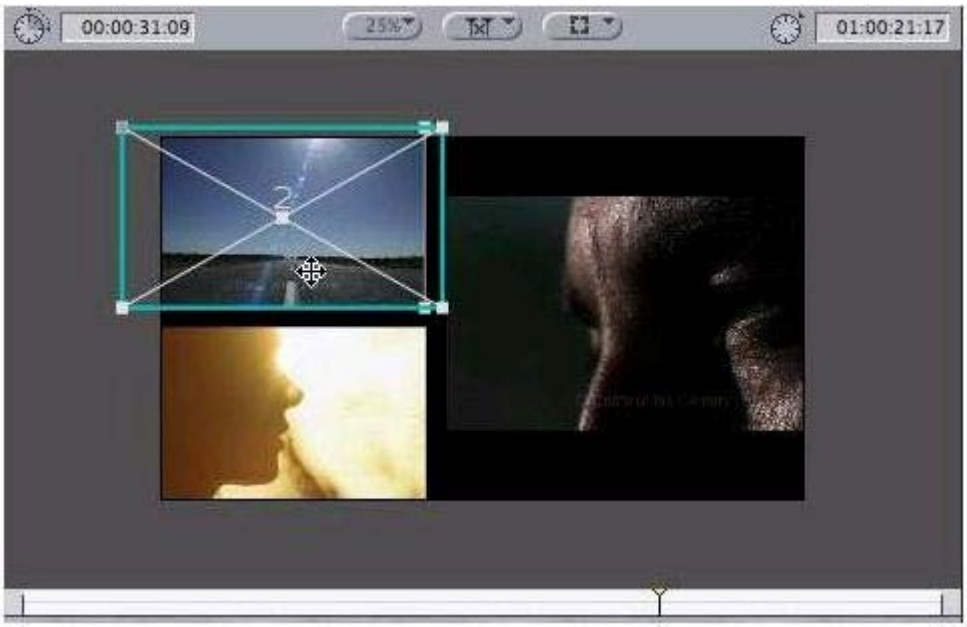

Which clip would be adjusted if you dragged left?(Select the best answer.)

A. Clip in Track V1
B. Clip in Track V2
C. Clip in Track V3
Answer: B

2.

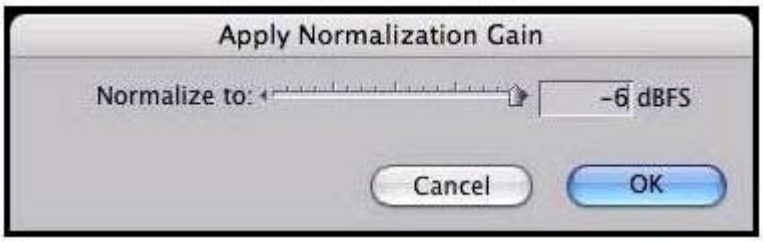

What is the result of applying the above to an audio clip?(Select the best answer.)

A. The lowest dB reading for the clip will be -6 dB in the Audio Meters.
B. The average dB reading for the clip will be -6 dB in the Audio Meters.
C. The peak dB reading for the clip will be -6 dB in the Audio Meters.
Answer: C

3. Where are Voice Over tool recordings saved?(Select the best answer.)
A. Audio Renders
B. Autosave Vault
C. Capture Scratch
D. Render Files
Answer: C

4. Which Video Filters category contains the Broadcast Safe filter?(Select the best answer.)
A. Channel
B. Color Correction
C. Image Control

D. QuickTime
E. Video
Answer: B

5.

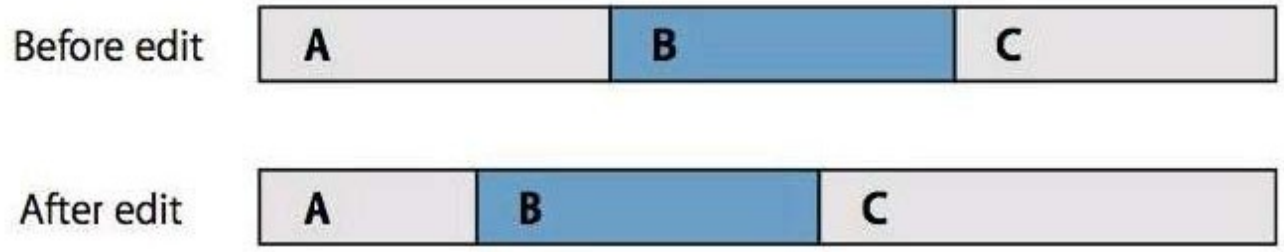

Which tool will let you perform the edit shown above with a single mouse drag?(Select the best answer.)

A. Ripple Tool
B. Roll Tool
C. Slide Tool
D. Slip Tool
Answer: B

6. What is a standard audio CD's sample rate?(Select the best answer.)
A. 24 kHz
B. 32 kHz
C. 44.1 kHz
D. 48 kHz
Answer: C

7. You want to output an HDV sequence to HDV tape. Which output option should you select?(Select the best answer.)
A. Edit to Tape
B. Print to Video
C. QuickTime Movie
D. QuickTime Conversion
Answer: B

8.

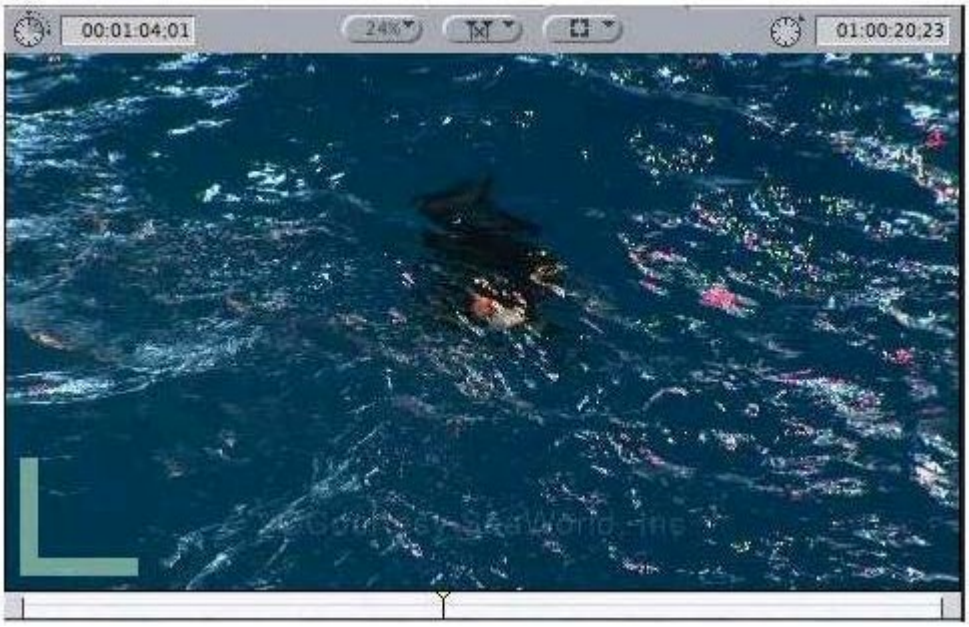

What does the visual indicator (overlay) at the bottom-left of the Canvas represent?(Select the best answer.)

A. The first frame of an edited clip in the Timeline.
B. The last frame of an edited clip in the Timeline.
C. End of a Sequence
Answer: A

9. What are the four modifier keys?(Select the FOUR best answers.)
A. Tab
B. Shift
C. Command
D. Option
E. Control
Answer: BCDE

10. What are ways that you can launch Final Cut Pro?(Select all that apply.)
A. Double-click the Final Cut Pro icon in the Applications folder.
B. Single-click the Final Cut Pro icon in the Dock.
C. Double-click a Final Cut Pro project file.
Answer: ABC

11. What menu command lets you ingest files, such as graphics, from your hard drive?(Select the best answer.)
A. Import
B. Export
C. Log and Capture
D. Send To
Answer: A

12.

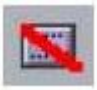

The above icon may represent _____.(Select all that apply.)

A. an offline clip
B. a clip whose media file you recently renamed in the Finder
C. a clip whose media file you recently relocated in the Finder
D. a clip that does not contain linked audio
E. a clip that has been logged but not captured
Answer: ABCE

13.

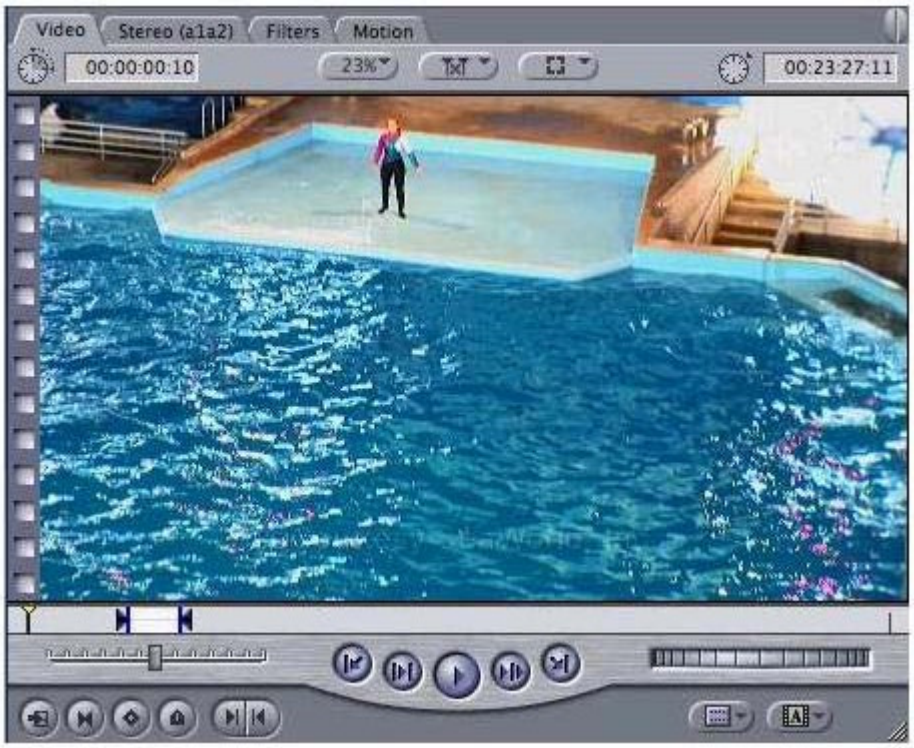

What does the visual indicator (overlay) along the left side of the Viewer represent?(Select the best answer.)

A. The first frame of a clip's media.
B. The last frame of a clip's media.
C. Start of a Sequence
D. End of a Sequence
Answer: A

14. Which tab displays a clip's Opacity parameter?(Select the best answer.)
A. Video
B. Controls
C. Filters
D. Motion
Answer: D

15. Which THREE filters create a composite effect?(Select the THREE best answers.)
A. Mask Shape
B. Chroma Keyer
C. Insect Eye
D. Gaussian Blur
E. Eight-Point Garbage Matte
Answer: ABE