KTest

更に上のクオリティ　更に上のサービス

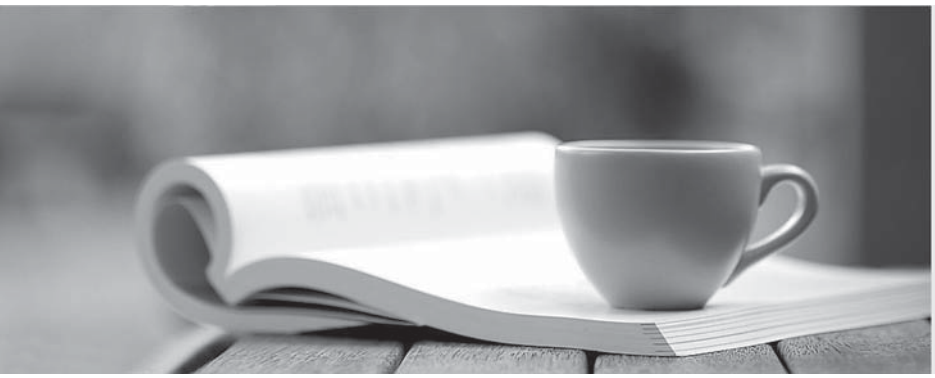

問題集

http://www.ktest.jp

1年で無料進級することに提供する

Exam : **9L0-827**

Title : Logic Pro 9 Level One End User Exam

Version : Demo

1.Which actions allow you to open the Edit Marker dialog for a sequence marker? (Select all that apply)
A. Command-double-click the marker.
B. With the playhead on the marker, press M.
C. Control-click the marker.
Answer: A, B

2.Which keyboard shortcut allows you to view the entire sequence within the Timeline Window.?
A. Command-Z
B. Control-Z
C. Option-Z
D. Shift-Z
Answer: D

3.

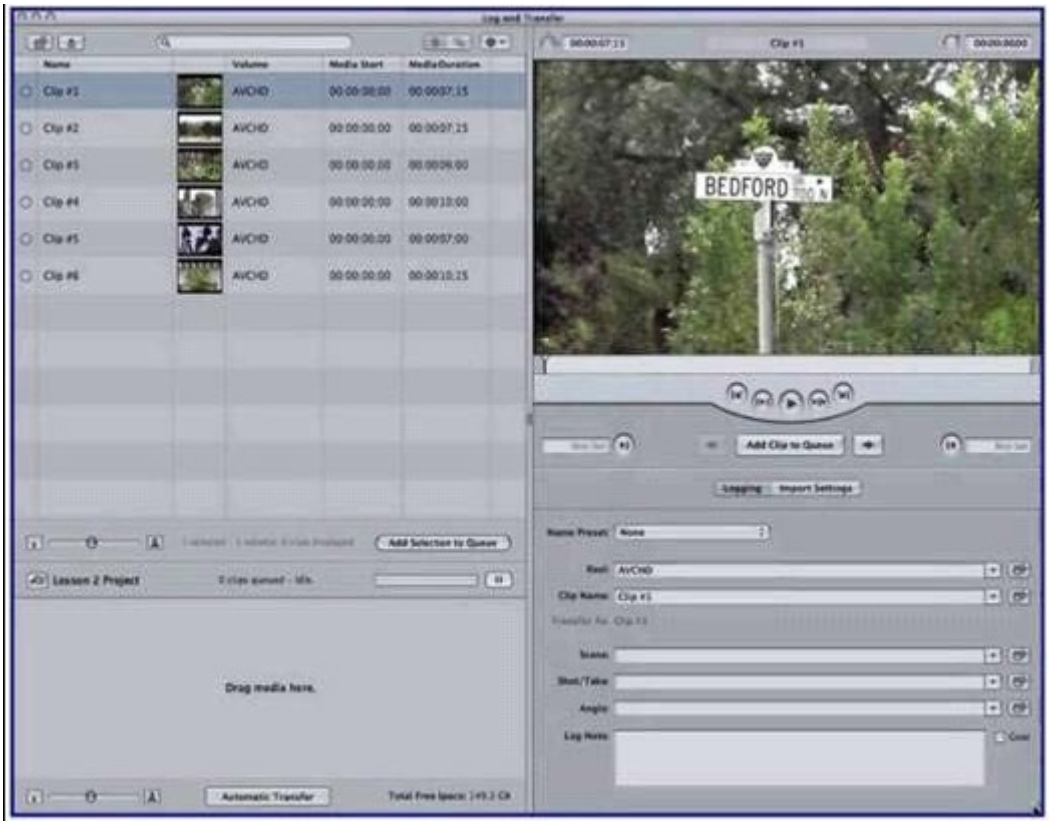

HOTSPOT
In the Log and Transfer window below, click the icon that allows you to choose the Apple ProRes format for converting AVCHD footage.

Answer: Pending

4.

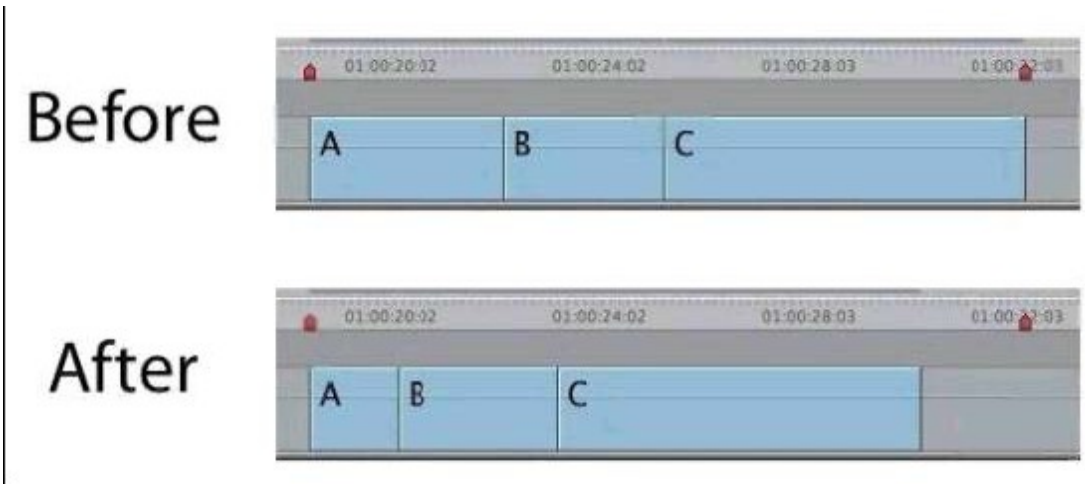

Which tool would perform the Before/After edit scenario shown above with the least amount of clicks or keystrokes?

A. Ripple
B. Roll
C. Slide
D. Slip
Answer: A

5.

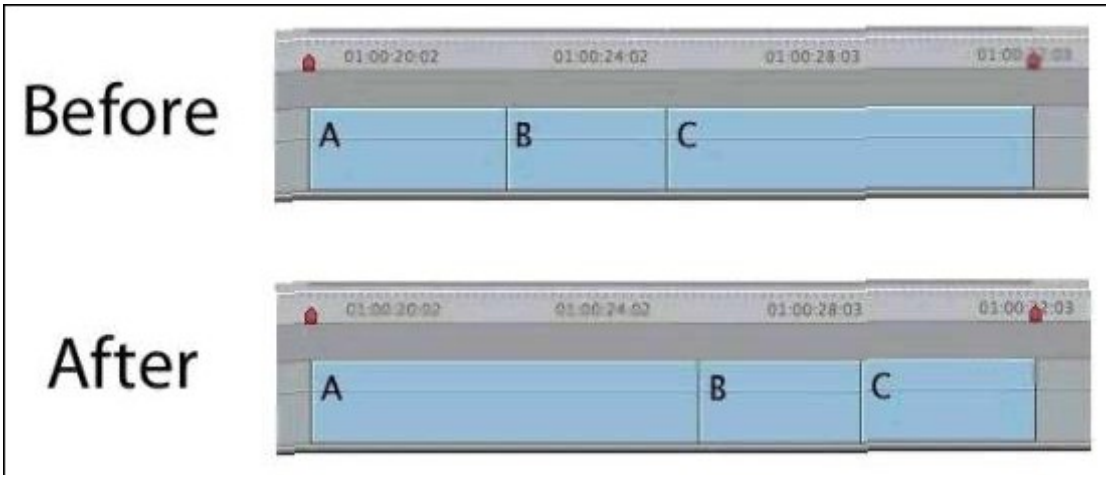

Which tool would perform the Before/After edit scenario shown above with the least amount of clicks or keystrokes? (NOTE: Two edit points changed simultaneously.)

A. Ripple
B. Roll
C. Slide
D. Slip
Answer: C

6.HOTSPOT

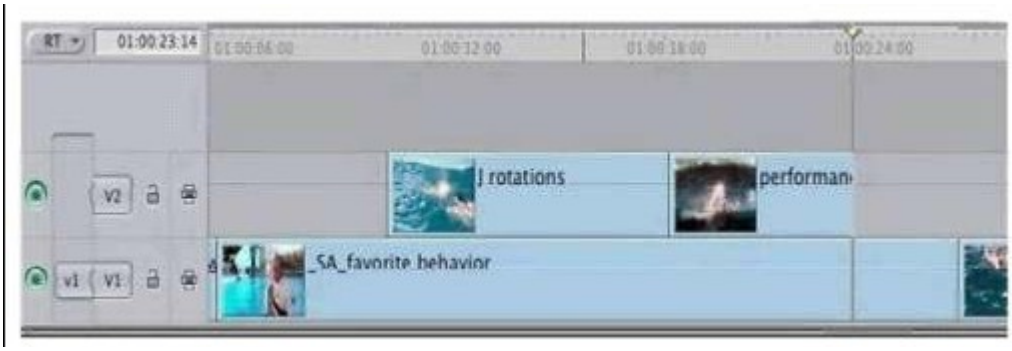

In the image below, click the icon that allows you to make a Lift edit, as shown above.

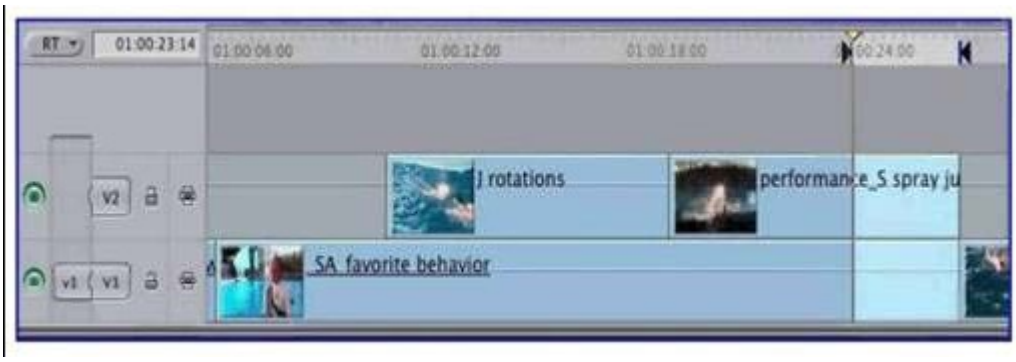

Answer: Pending

7.

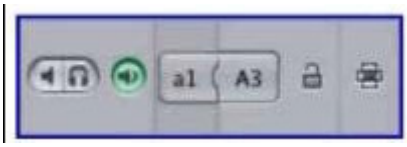

HOTSPOT

In the image below, click the Solo button for A3.

Answer: Pending

8.

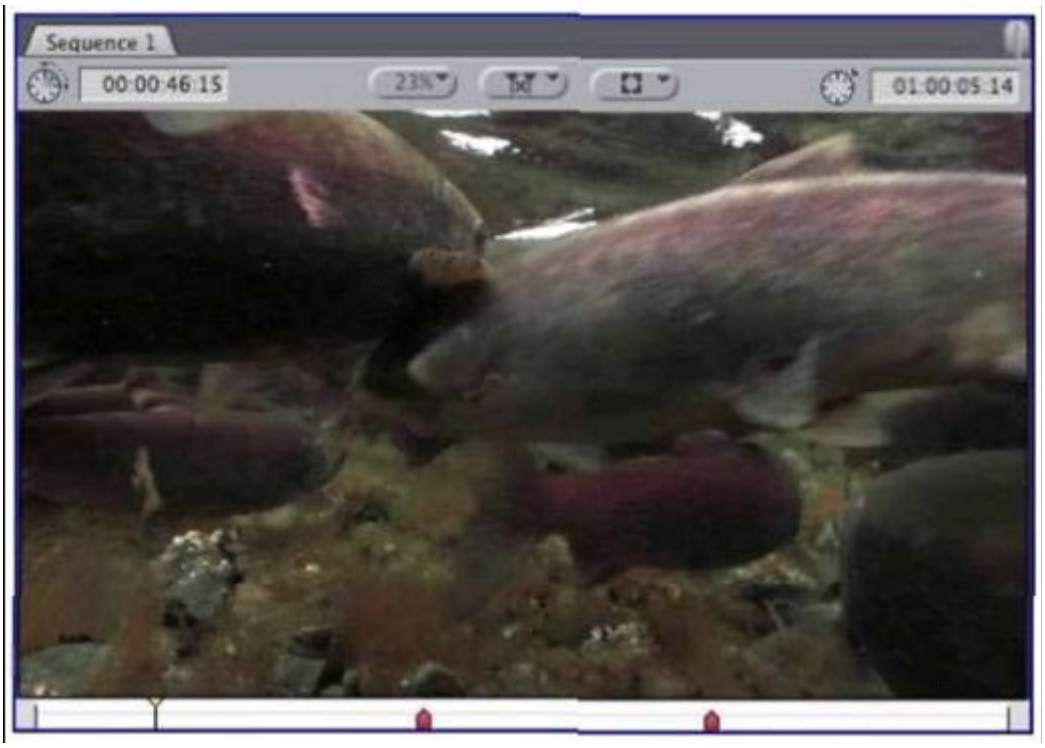

HOTSPOT

In the image below, click the icon that allows you to display Title Safe.

Answer: Pending

9.

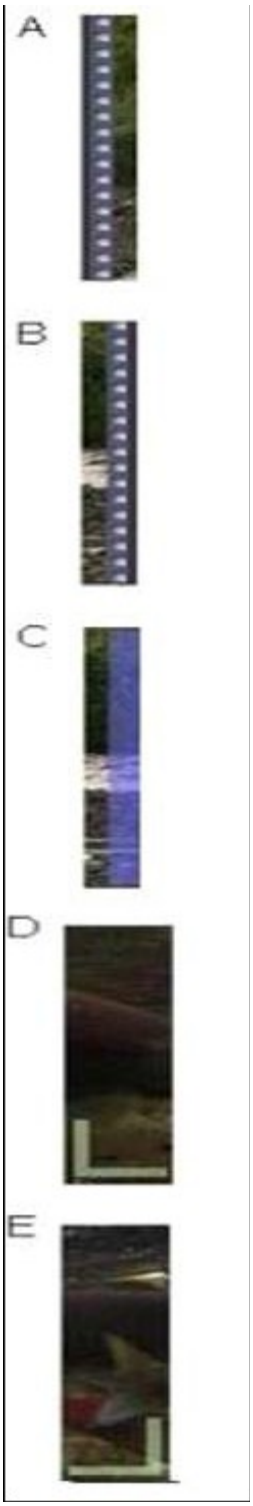

Which overlay displayed below indicates the Canvas playhead is parked at the end of a sequence?

A. Option A
B. Option B
C. Option C
D. Option D
E. Option E
Answer: C

10.Which reconnect option allows you to manually navigate to a source media file?

A. Batch
B. Forget
C. Locate
D. Search
Answer: C